W1 – 6.3 Transformations of Exponential and Logarithmic Functions
MHF4U
Jensen

1) Write the letter of the equation under the corresponding graph

A) $y = \log(x - 3)$ **B)** $y = \log x - 3$ **C)** $y = \log(x + 3)$ **D)** $y = \log x + 3$

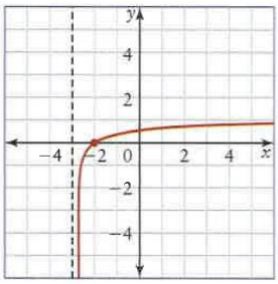	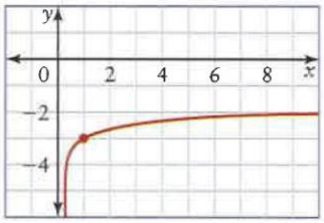	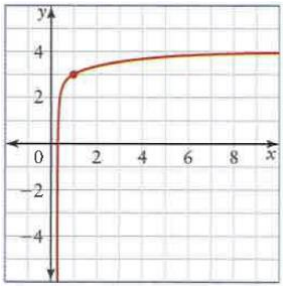	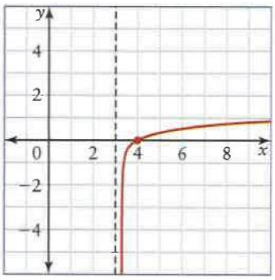

2) Sketch a graph of each of the following logarithmic functions by applying transformations to the parent function. Make sure to identify key points such as asymptotes and x-intercepts.

a)

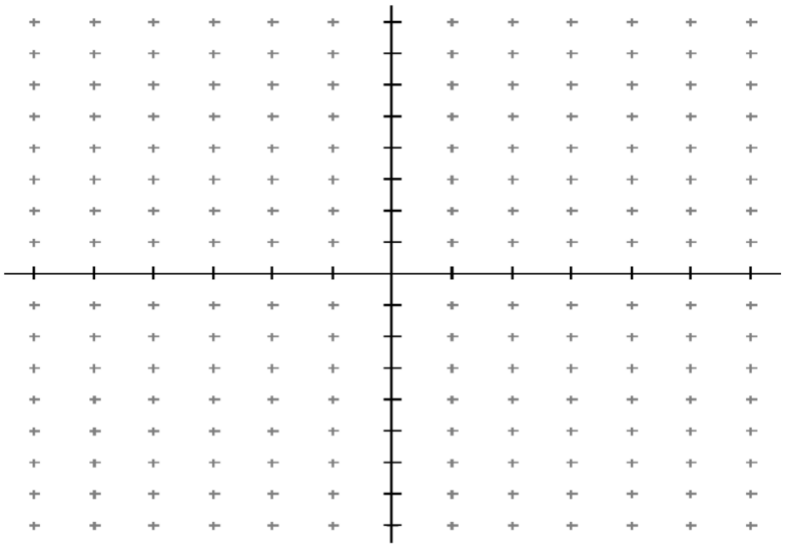

$f(x) = -2\log_2 x - 1$

b)

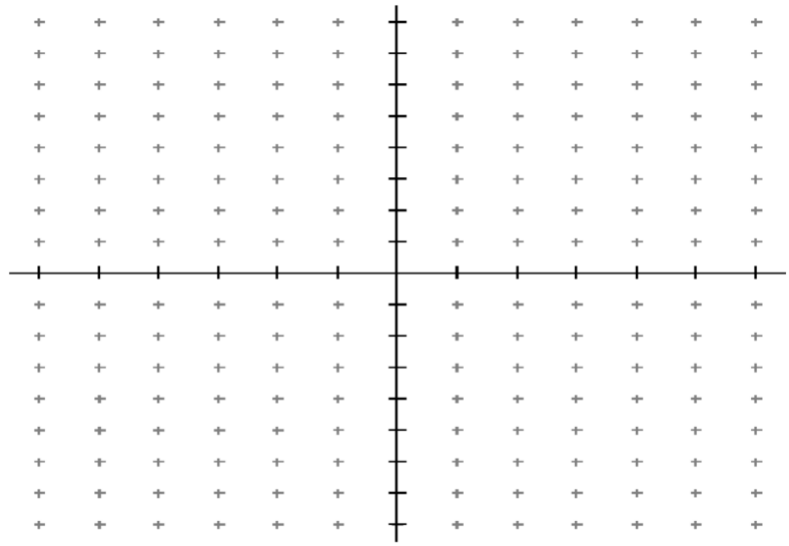

$g(x) = \log_4(x - 1) + 4$

c)

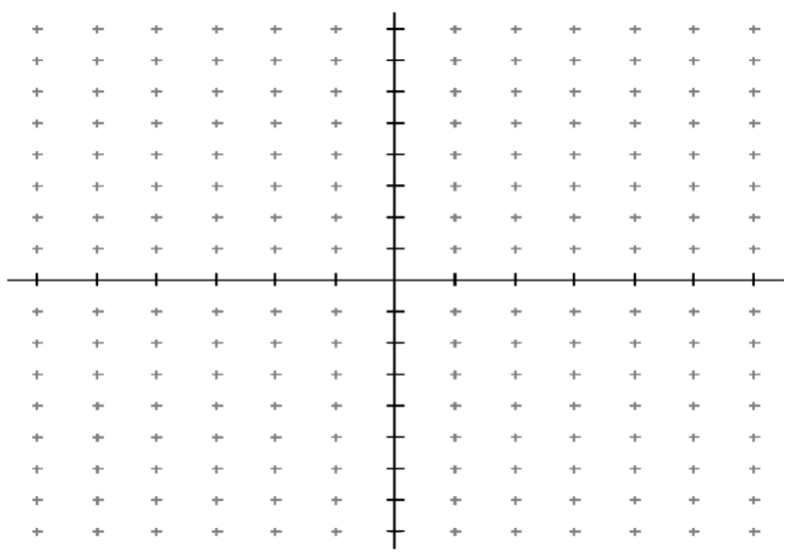

$h(x) = 4\log_3\left[\frac{1}{2}(x + 2)\right] - 3$

3) Sketch a graph of each of the following exponential functions by applying transformations to the parent function. Make sure to identify key points such as asymptotes and y-intercepts.

a)

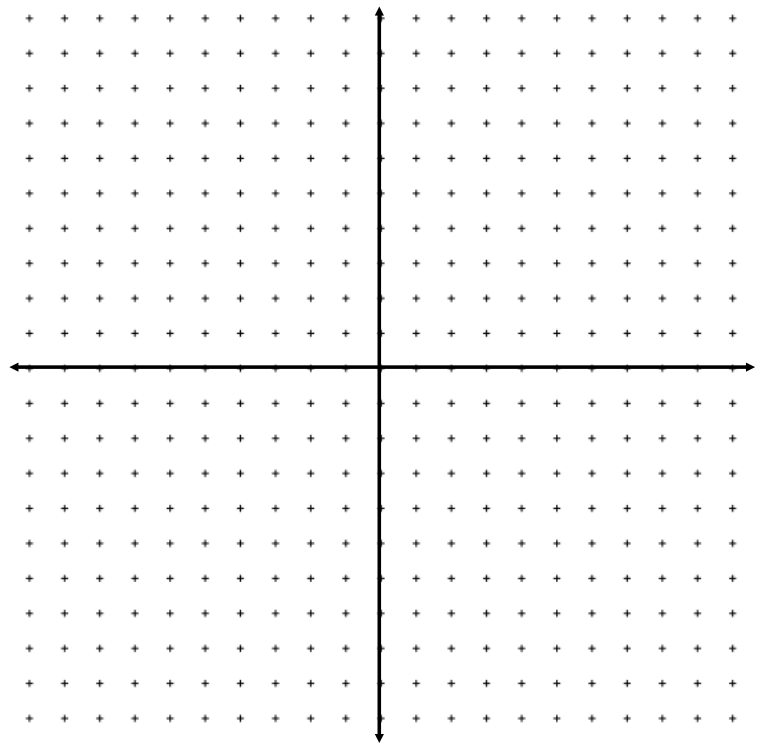

$f(x) = -3(2)^x + 1$

b)

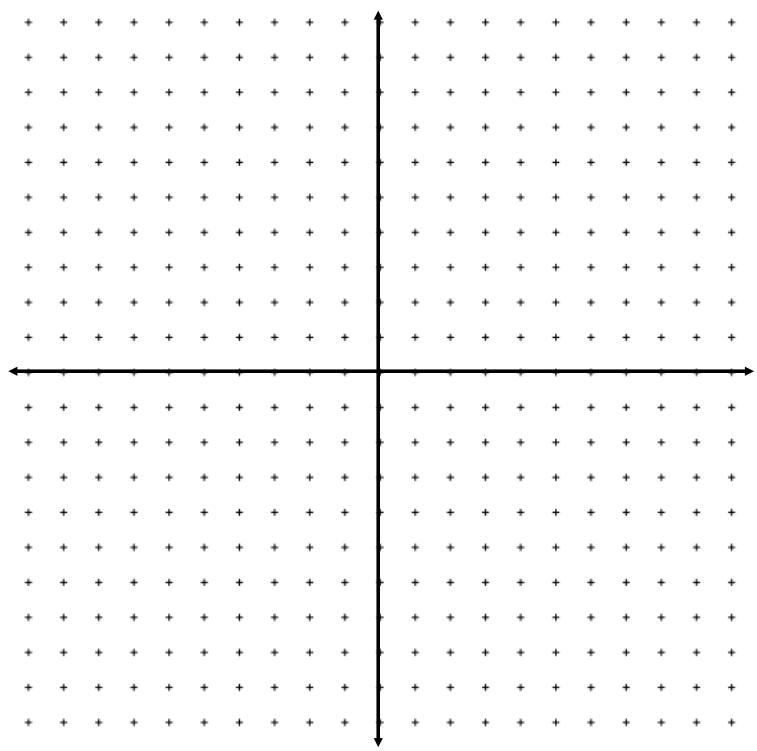

$g(x) = 3^{x-3} - 4$

c)

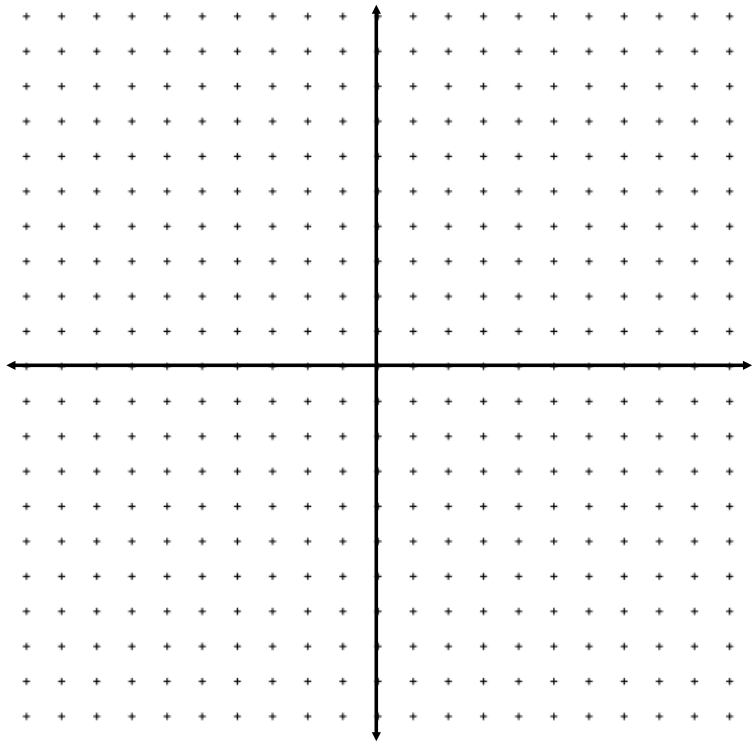

$h(x) = 2(4)^{\frac{1}{2}(x+1)} - 3$